## 4.6 Extra Practice

**1.**

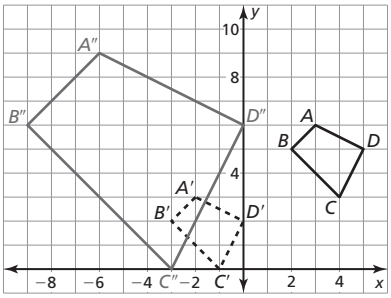


**2.**

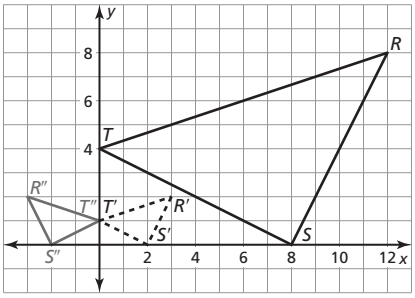


**3.**

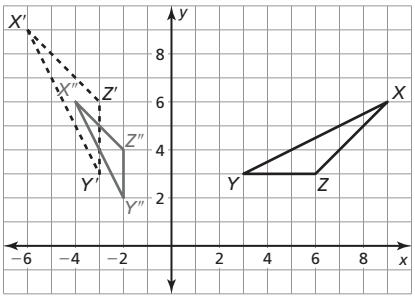


**4.** *Sample answer:* dilation with center at the origin and a scale factor of $\frac{1}{2}$ followed by a translation 4 units right and 1 unit down

**5.** *Sample answer:* reflection in the $y$-axis followed by a dilation with center at the origin and a scale factor of 2

**6.** *Sample answer:* dilation with center at the origin and a scale factor of $\frac{1}{3}$ followed by a 90° rotation about the origin