Name _____ Date _____

9.2 Notetaking with Vocabulary (continued)

Extra Practice

In Exercises 1–4, find the value of *x*. Write your answer in simplest form.

1.

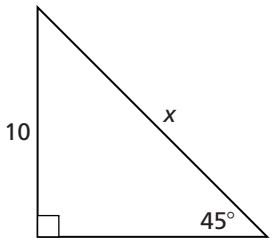

2.

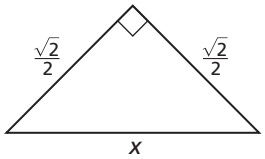

3.

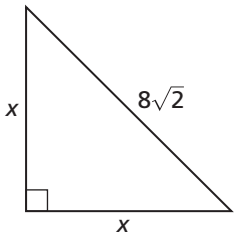

4.

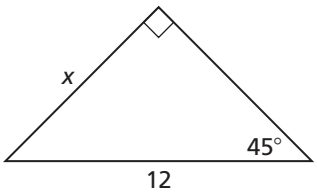

In Exercises 5–7, find the values of *x* and *y*. Write your answers in simplest form.

5.

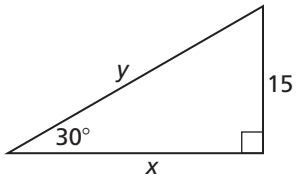

6.

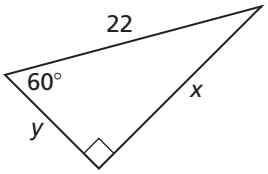

7.

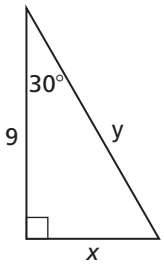

Copyright © Big Ideas Learning, LLC
All rights reserved.