Name _____ Date _____

10.5 Notetaking with Vocabulary (continued)

Extra Practice

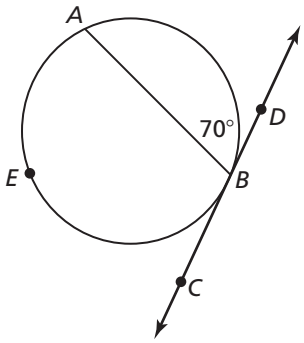

In Exercises 1–3, $\overleftrightarrow{CD}$ is tangent to the circle. Find the indicated measure.

1. $m\angle ABC$

2. $m\widehat{AB}$

3. $m\widehat{AEB}$

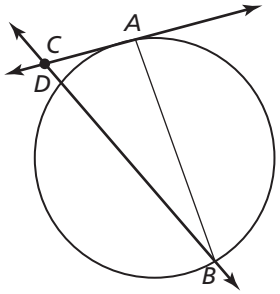

In Exercises 4 and 5, $m\widehat{ADB} = 220°$ and $m\angle B = 21°$. Find the indicated measure.

4. $m\widehat{AB}$

5. $m\angle ACB$

In Exercises 6–9, find the value of *x*.

6.

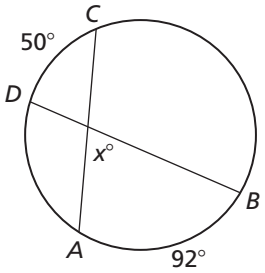

7.

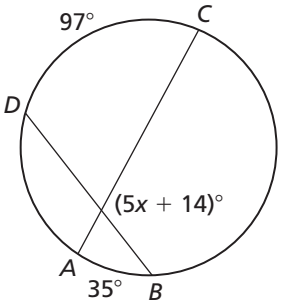

8.

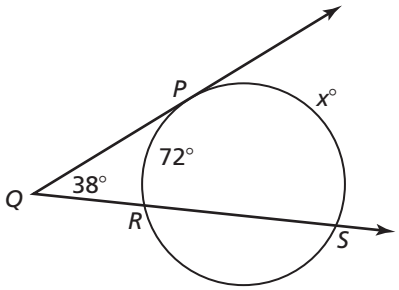

9.

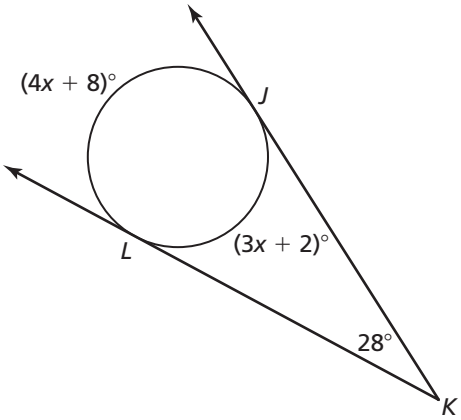

Copyright © Big Ideas Learning, LLC
All rights reserved.