Geometry 1-2 Name_____

Assignment

Date_____ Period____

Find the interior angle sum for each polygon. Round your answer to the nearest tenth, if necessary.

1)

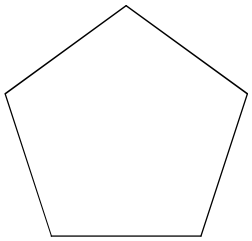

2)

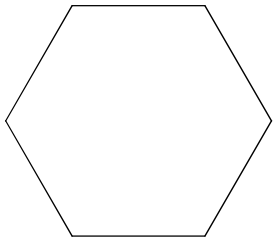

3)

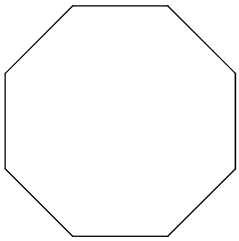

4)

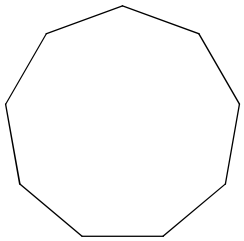

5)

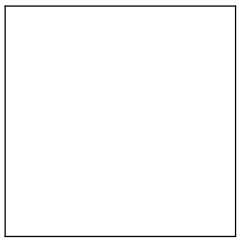

6)

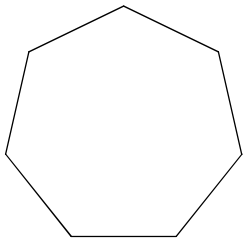

Find the measure of one interior angle in each regular polygon. Round your answers to the nearest tenth, if necessary.

7)

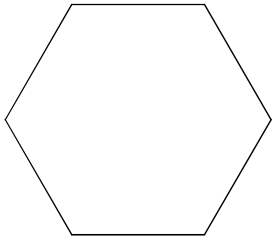

8)

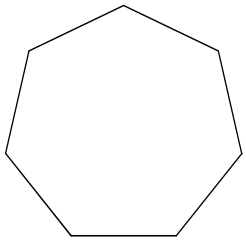

9)

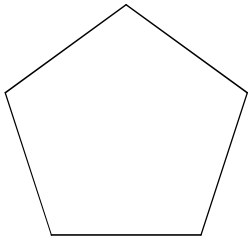

10)

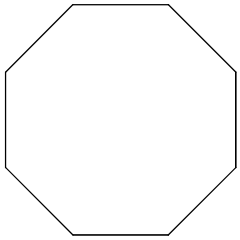

Find the measure of one exterior angle in each regular polygon. Round your answers to the nearest tenth, if necessary.

11)

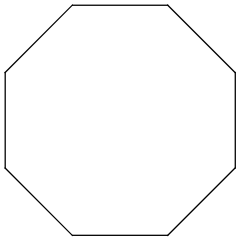

12)

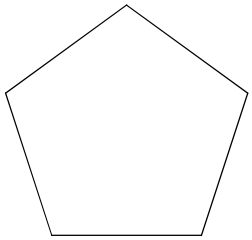

13)

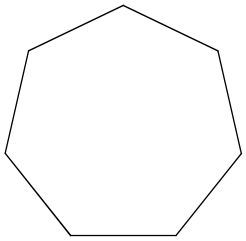

14)

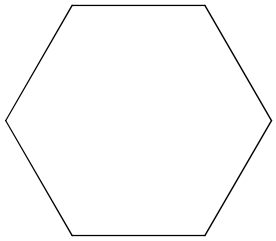

Indicate which polygons are clearly NOT regular.

15)

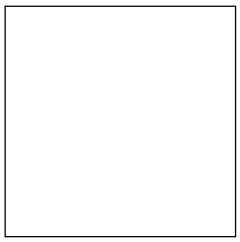

16)

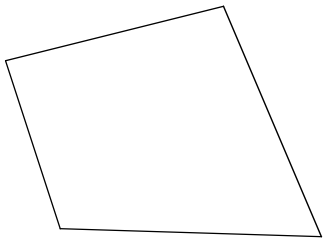

17)

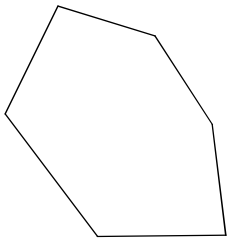

18)

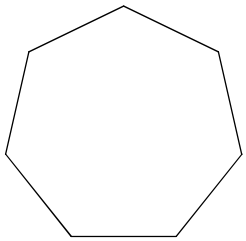

Find the measure of each angle indicated.

19)

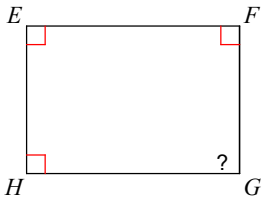

20)

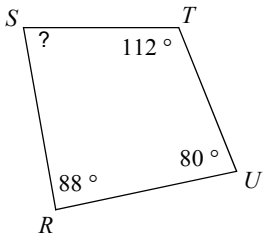