Geometry 1-2 Name_____

Assignment

Date_____ Period____

Find the circumference. Use your calculator's value of π. Round answers to the nearest tenth.

1)

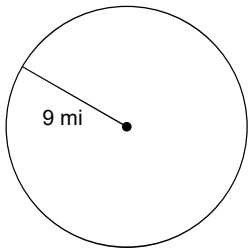

2)

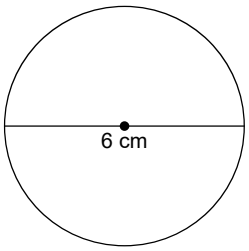

Find the area. Use your calculator's value of π. Round your answers to the nearest tenth.

3)

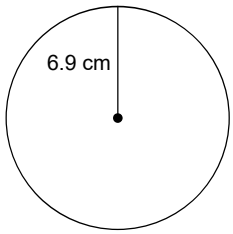

4)

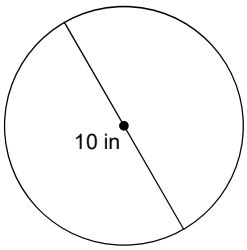

Find the diameter of each circle. Use your calculator's π. Round answers to the nearest tenth.

5) circumference = 12.6 in

6) area = 78.5 yd²

Find the length of each arc. Leave your answers in terms of π.

7)

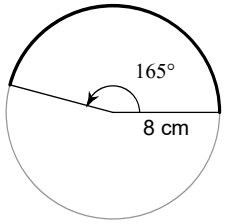

8)

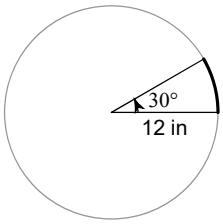

Find the area of each sector. Leave your answers in terms of π.

9)

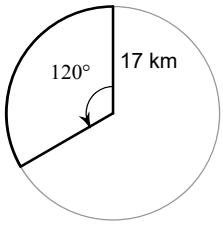

10)

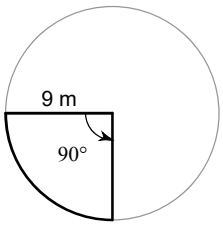