Geometry 1-2 Name_____

Assignment

Date_____ Period____

Construct a line segment PERPENDICULAR to the given segment through the given point.

1)

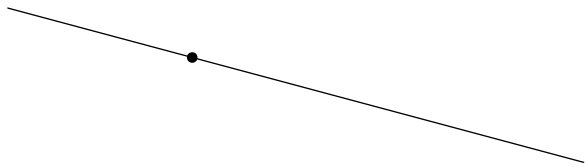

2)

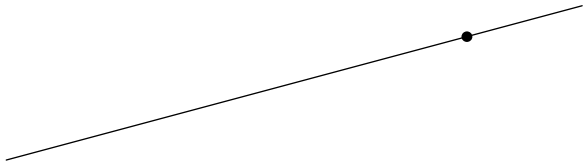

3)

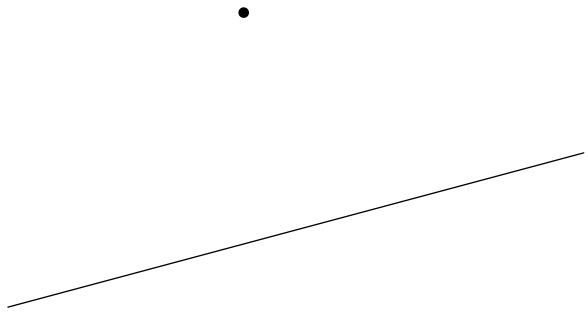

4)

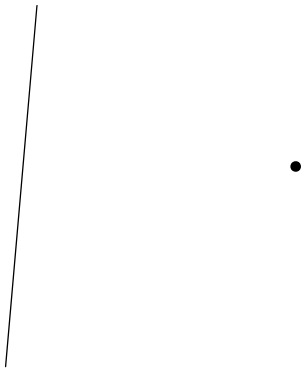

Construct a line segment PARALLEL to the given segment through the given point.

5)

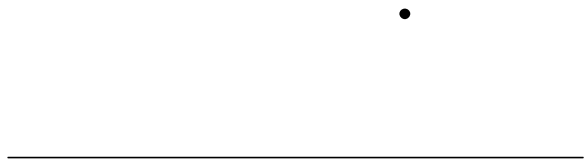

6)

7)

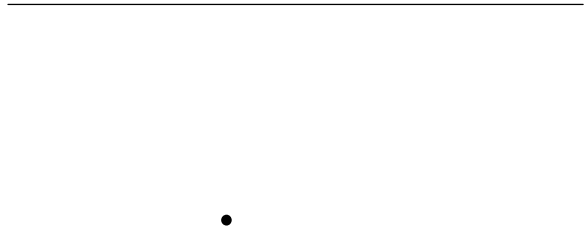

8)

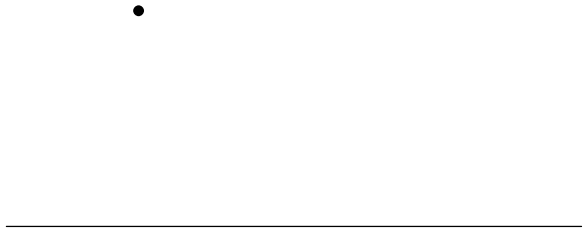